Name _____

Find and Draw Lines of Symmetry

Essential Question How do you find lines of symmetry?

Common Core **Geometry—4.G.A.3**

MATHEMATICAL PRACTICES
MP1, MP7, MP8

Unlock the Problem

How many lines of symmetry does each polygon have?

Activity 1 Find lines of symmetry.

Materials ■ isometric and square dot paper ■ straightedge

STEP 1

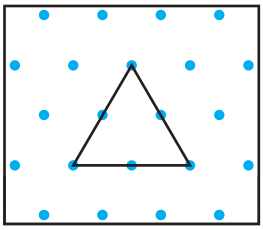

Draw a triangle like the one shown, so all sides have equal length.

STEP 2

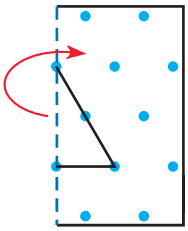

Fold the triangle in different ways to test for line symmetry. Draw along the fold lines that are lines of symmetry.

- Is there a line of symmetry if you fold the paper horizontally?

_____

STEP 3

Repeat the steps for each polygon shown. Complete the table.

Polygon	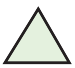 Triangle	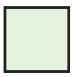 Square	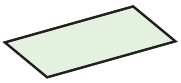 Parallelogram	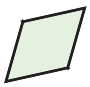 Rhombus	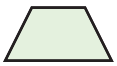 Trapezoid	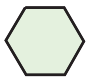 Hexagon
Number of Sides	3					
Number of Lines of Symmetry	3					

- In a regular polygon, all sides are of equal length and all angles are equal. What do you notice about the number of lines of symmetry in regular polygons?

_____

_____

Math Talk MATHEMATICAL PRACTICES 8

Use Repeated Reasoning
How many lines of symmetry does a circle have? Explain.

© Houghton Mifflin Harcourt Publishing Company

Activity 2 Make designs that have line symmetry.

Materials ■ pattern blocks

Make a design by using more than one pattern block. Record your design. Draw the line or lines of symmetry.

ERROR Alert

To avoid errors, you may use a mirror to check for line symmetry.

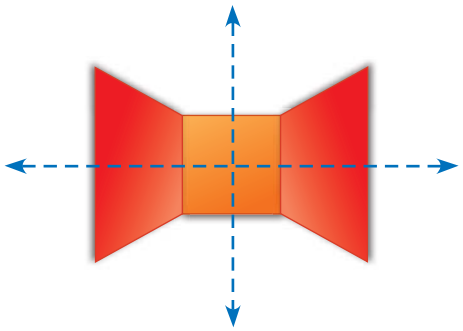

Make a design with 2 lines of symmetry.

Make a design with 1 line of symmetry.

Make a design with more than 2 lines of symmetry.

Make a design with zero lines of symmetry.

Share and Show

MATH BOARD

1.

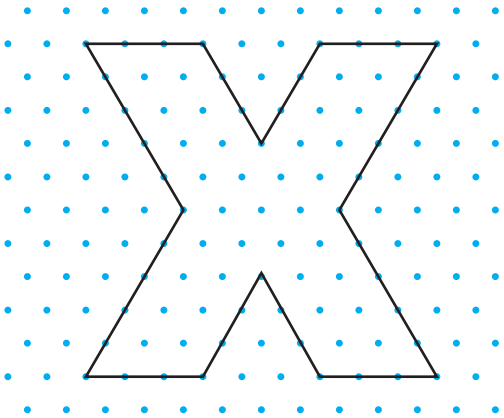

The shape at the right has line symmetry. Draw the 2 lines of symmetry.

© Houghton Mifflin Harcourt Publishing Company

Name _____

Tell whether the shape appears to have zero lines, 1 line, or more than 1 line of symmetry. Write *zero, 1,* or *more than 1*.

2. 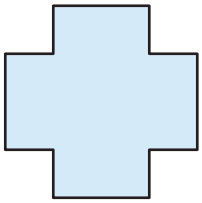

3. 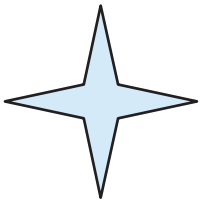

4. 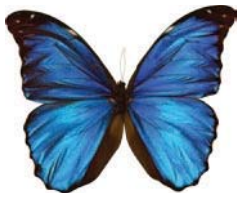

5. 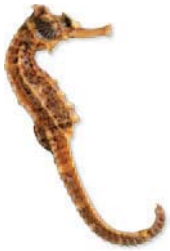

Math Talk MATHEMATICAL PRACTICES 1

Analyze Explain how you can find lines of symmetry for a shape.

On Your Own

Tell whether the shape appears to have zero lines, 1 line, or more than 1 line of symmetry. Write *zero, 1,* or *more than 1*.

6. 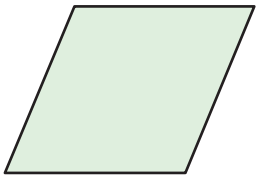

7. 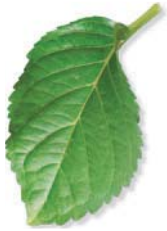

8. 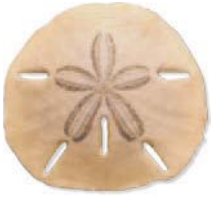

9. 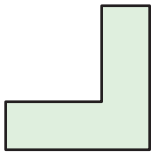

Practice: Copy and Solve **Does the design have line symmetry? Write *yes* or *no*. If your answer is *yes*, draw all lines of symmetry.**

10. 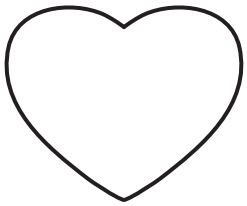

11. 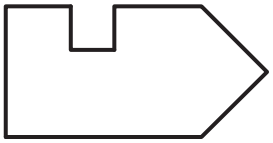

12. 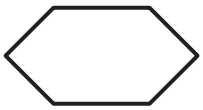

13. 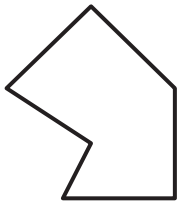

14. GO DEEPER Draw a figure that has 5 sides and exactly 1 line of symmetry.

© Houghton Mifflin Harcourt Publishing Company • Image Credits: (tr) ©Siede Preis/Photodisc/Getty Images; (cl) ©Getty Images/Photodisc; (cr) ©Siede Preis/PhotoDisc/Getty Images; (tc) ©Charles Smith/Corbis

Problem Solving • Applications

Use the chart for 15–17.

A	H	S
B	I	T
C	J	U
D	L	V
E	N	W

15. GO DEEPER Which letters appear to have only 1 line of symmetry?

_____

16. Which letters appear to have zero lines of symmetry?

_____

17. THINK SMARTER The letter C has horizontal symmetry. The letter A has vertical symmetry. Which letters appear to have both horizontal and vertical symmetry?

_____

Math on the Spot

18.

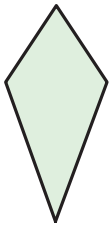

MATHEMATICAL PRACTICE 3 **Verify the Reasoning of Others** Jeff says that the shape has only 2 lines of symmetry.

Does his statement make sense? Explain.

_____

_____

_____

Personal Math Trainer

19.

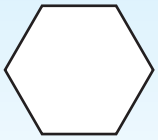

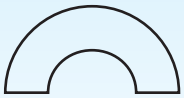

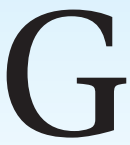

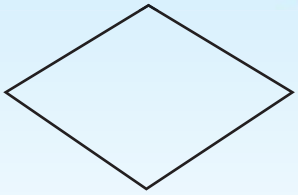

THINK SMARTER+ Match each figure with the correct number of lines of symmetry it has.

0 lines of symmetry	1 line of symmetry	2 lines of symmetry	More than 2 lines of symmetry

© Houghton Mifflin Harcourt Publishing Company

Name _____

Find and Draw Lines of Symmetry

Common Core

COMMON CORE STANDARD—4.G.A.3
Draw and identify lines and angles, and classify shapes by properties of their lines and angles.

Tell whether the shape appears to have zero lines, 1 line, or more than 1 line of symmetry. Write *zero, 1,* or *more than 1*.

1. 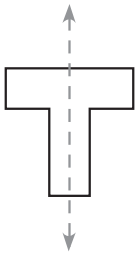
1

2. 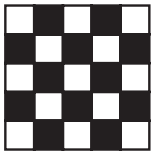
_____

3. 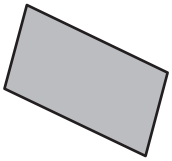
_____

4. 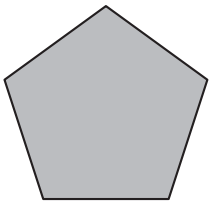
_____

Does the design have line symmetry? Write *yes* or *no*. If your answer is yes, draw all lines of symmetry.

5. 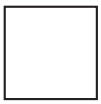
_____

6. 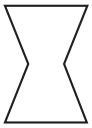
_____

7. 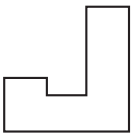
_____

8. 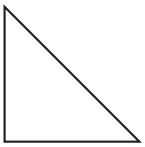
_____

Draw a shape for the statement. Draw the line or lines of symmetry.

9.

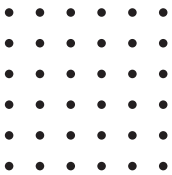

zero lines of symmetry

10.

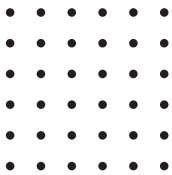

1 line of symmetry

11.

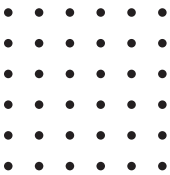

2 lines of symmetry

Problem Solving Real World

Use the chart for 12.

0	2	3	4
5	6	8	9

12. Which number or numbers appear to have 2 lines of symmetry?

_____

13. WRITE Math Draw a picture of a figure that has more than 3 lines of symmetry. Draw the lines of symmetry.

© Houghton Mifflin Harcourt Publishing Company

Lesson Check (4.G.A.3)

1.

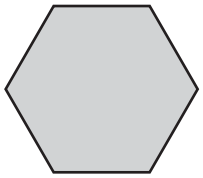

How many lines of symmetry does this shape appear to have?

_____

2. Draw a shape that has exactly 1 line of symmetry.

Spiral Review (4.NF.A.1, 4.NF.B.4b, 4.NF.C.6, 4.G.A.2)

3. Richard practiced each of 3 piano solos for $\frac{5}{12}$ hour. Expressed in simplest form, how long did he practice in all?

_____

4. Write a decimal that is equivalent to three and ten hundredths.

_____

5. Lynne used $\frac{3}{8}$ cup of flour and $\frac{1}{3}$ cup of sugar in a recipe. What number is a common denominator for $\frac{3}{8}$ and $\frac{1}{3}$?

_____

6. Kevin draws a figure that has four sides. All sides have the same length. His figure has no right angles. What figure does Kevin draw?

_____

© Houghton Mifflin Harcourt Publishing Company

FOR MORE PRACTICE GO TO THE Personal Math Trainer